Booklet

Unit - 13,14,15,16

Numbers to 20, Statistics, Time & Position

By/
T. Farah Ahmed

Student name	
Grade	

Q1) Choose the correct answer:

1)

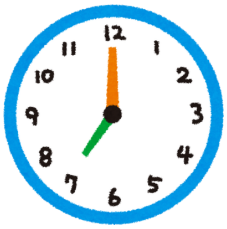

What time is it?

a) seven o'clock b) twelve o'clock c) three o'clock

---

2)

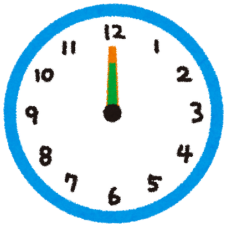

What time is it?

a) seven o'clock b) twelve o'clock c) three o'clock

---

3) 8 - 0 =…….

a) 7 b) 2 c) 8

---

4) 9 - 6 =…….

a) 3 b) 2 c) 6

5)

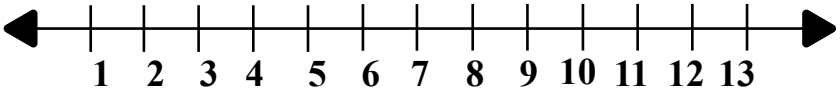

5 + 2 =…….

a) 7 b) 2 c) 5

---

6)

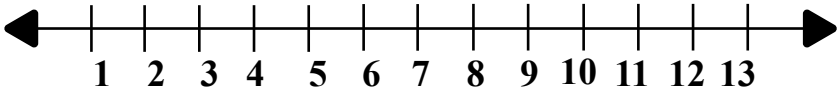

7 + 0 =……

a) 7 b) 2 c) 5

---

7)

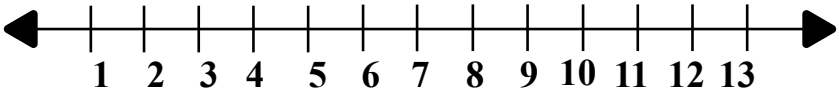

8 - 0 =…….

a) 7 b) 2 c) 5

---

8)

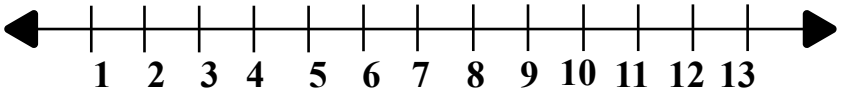

9 - 6 =…….

a) 3 b) 2 c) 6

9) Where is the 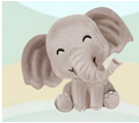 in the queue?

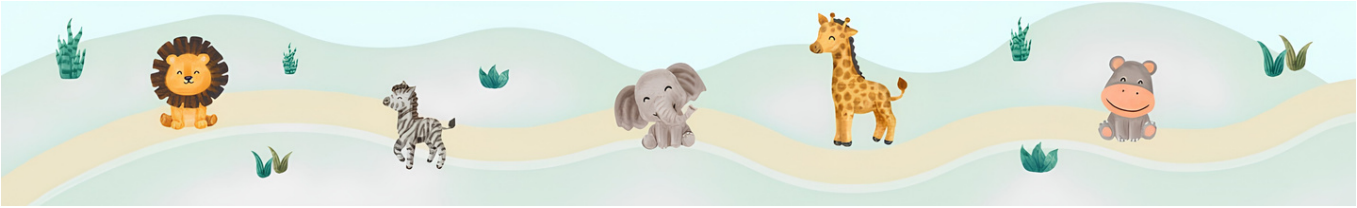

a) 1st b) 3rd c) 2nd

---

10) Who is between the 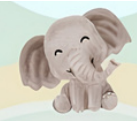 and the 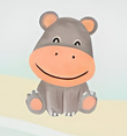 ?

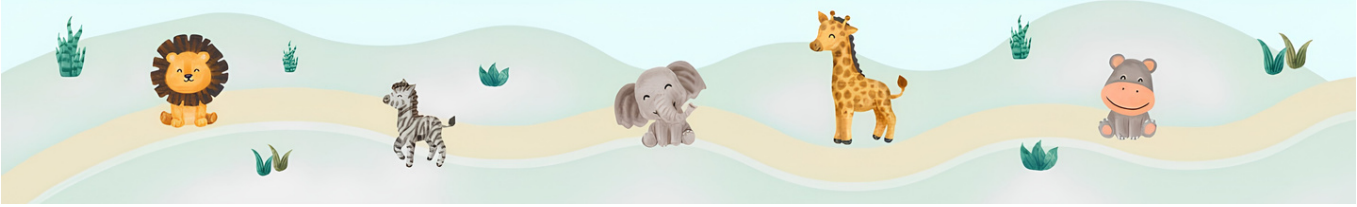

a) 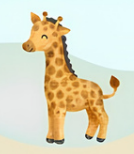 b) 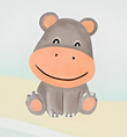 c) 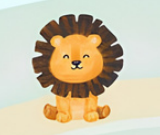

---

11)

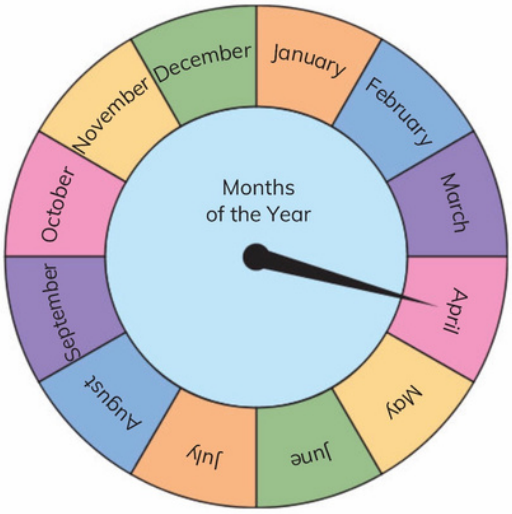

Which month will it be next?

a) April b) May

c) February

12)

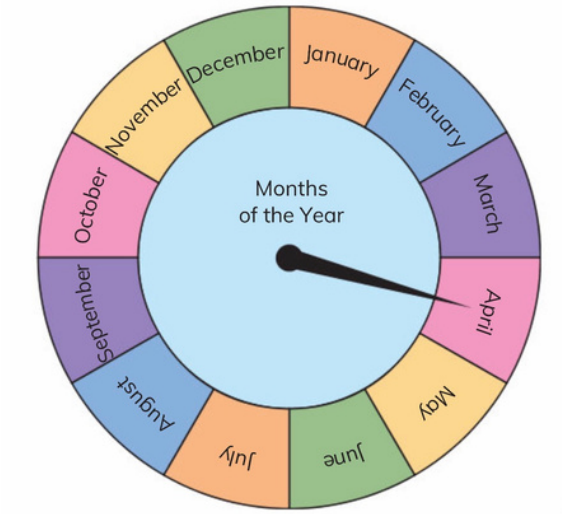

Which month will it be before?

a) April **b) May**

c) March

Q2)

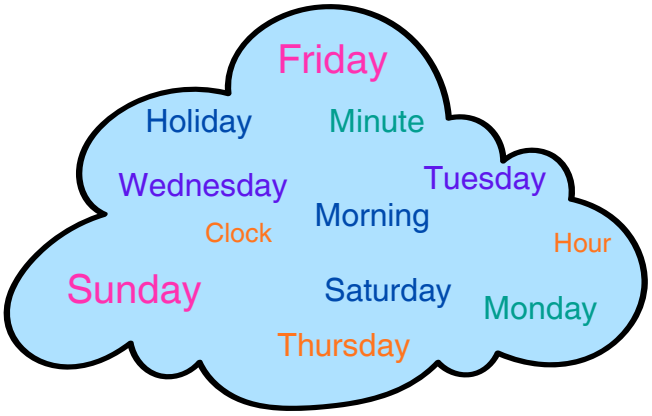

Write one day of the week in each box:

Q3)

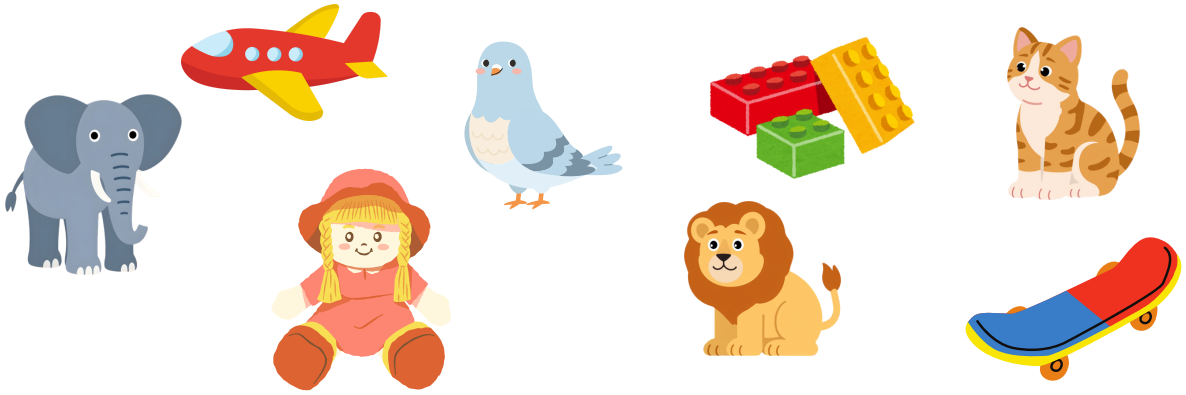

Draw lines to sort the toys into correct boxes:

Animals	Toys

Q4)

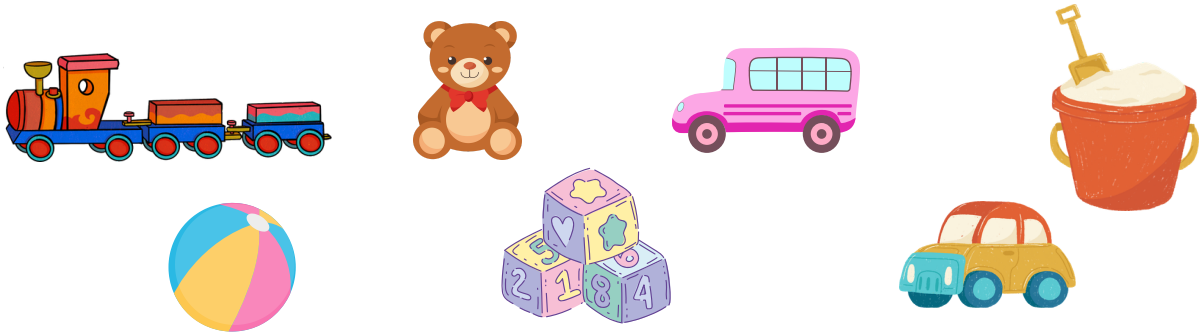

Draw lines to sort the toys into correct boxes:

Wheels	Not wheels

Q5) This table shows people's favourite animals in the zoo.
Use it to color in block diagram.

4				
3				
2				
1				
	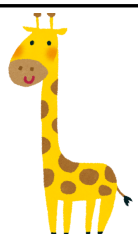	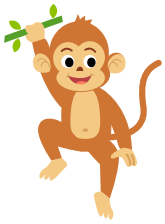	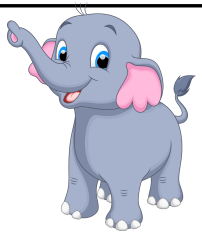	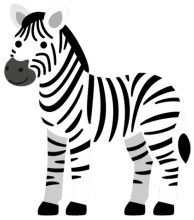

Favourite animals in the zoo	
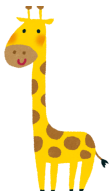	3
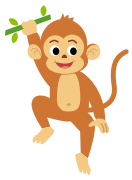	2
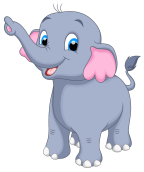	4
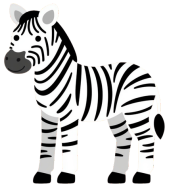	1

Q6) This block diagram shows people's favourite animals in the zoo. Use it to fill in the table.

4				
3				
2				
1				
	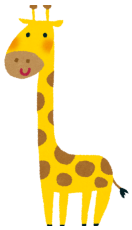	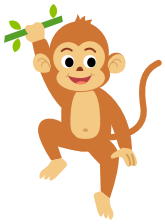	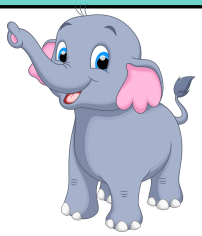	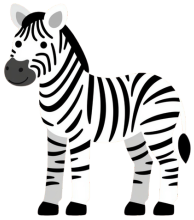

Favourite animals in the zoo	
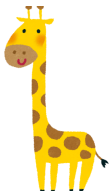	
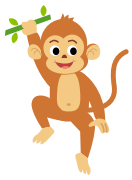	
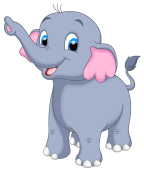	
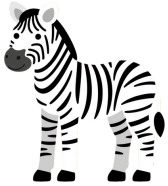	

Q7)

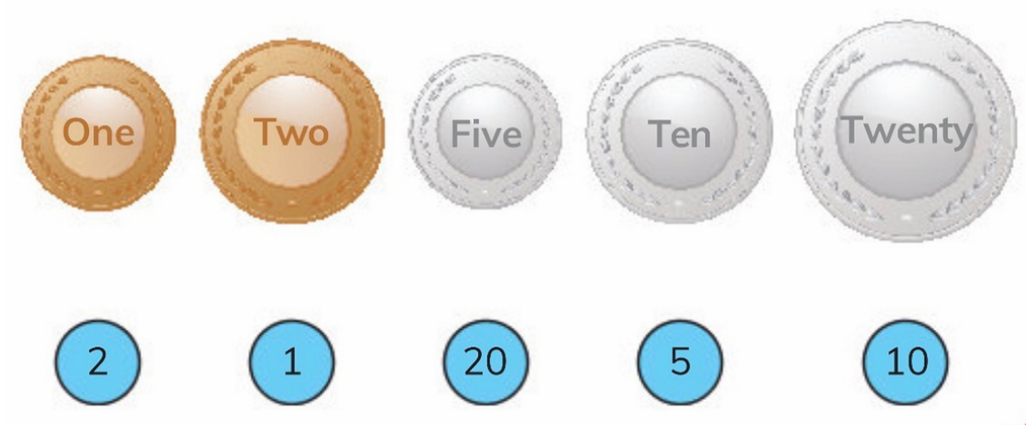

Match each coin to its value:

Q8)

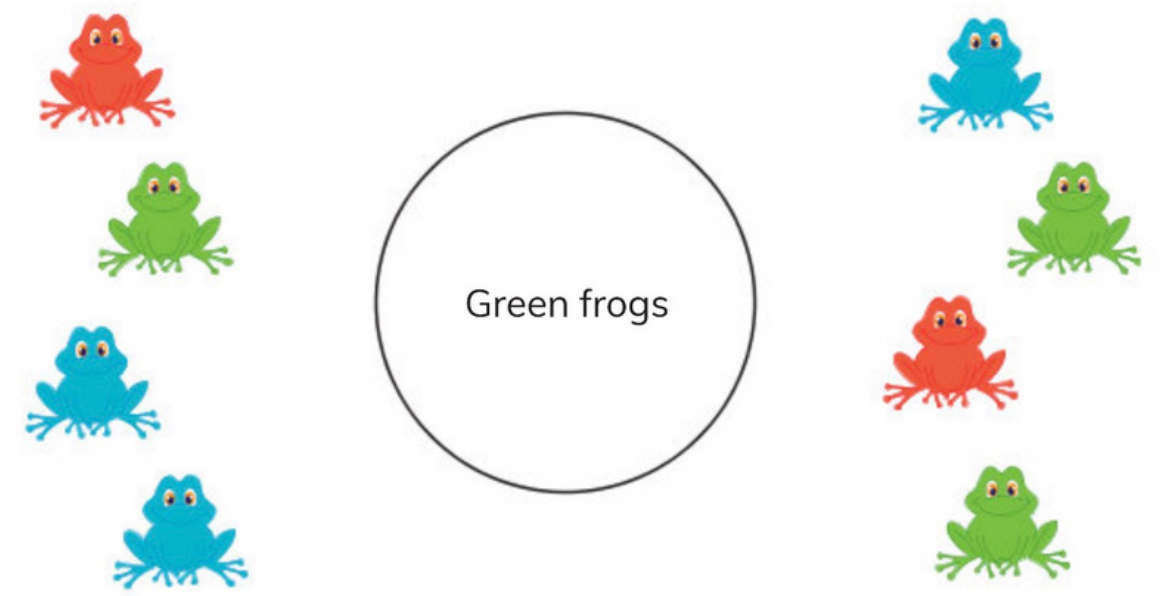

Sort the correct shape:

Q9) Where would you put these animals in the Venn Diagram?
Sort the correct letters:

a
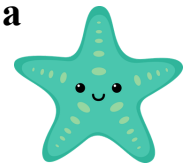

b
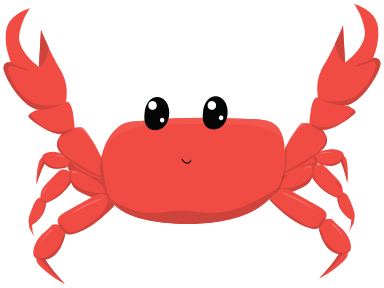

c
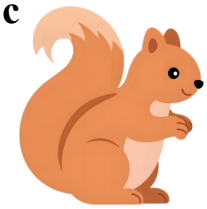

d
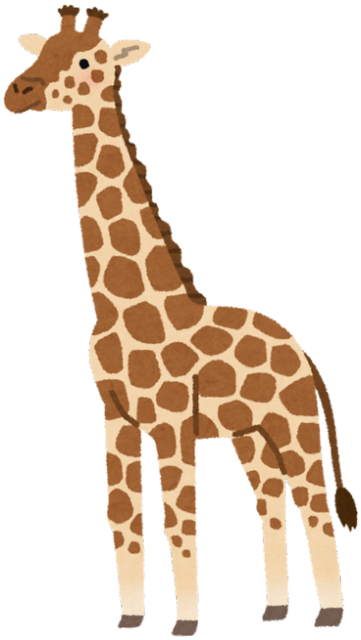

e
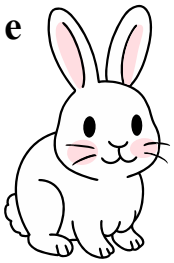

f
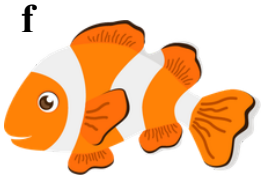

g
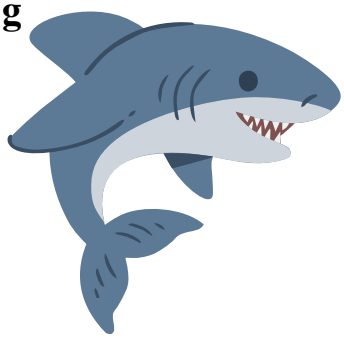

Lives in water

Q10) Sort numbers into odd or not odd:

1
2
3
4
5
6
7
8
9
10

Odd	Not odd

11
12
13
14
15
16
17
18
19
20

Q11) Make a list of 3 favorite toys:

_____

_____

_____

Q12)

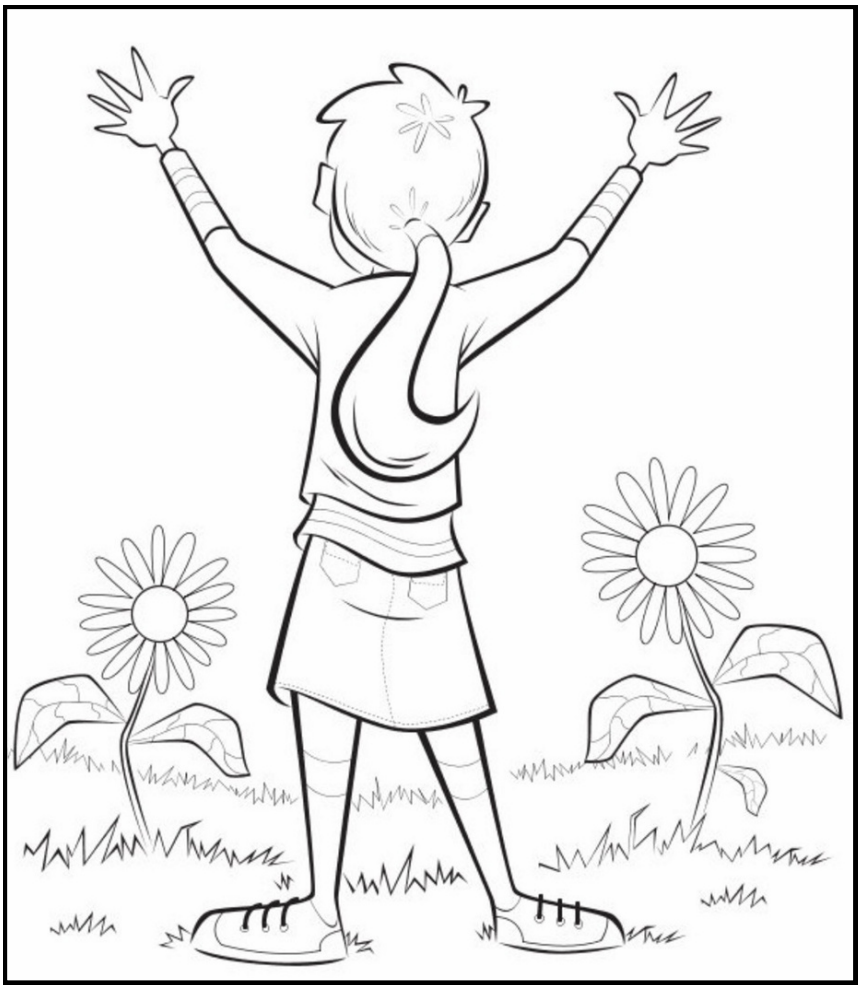

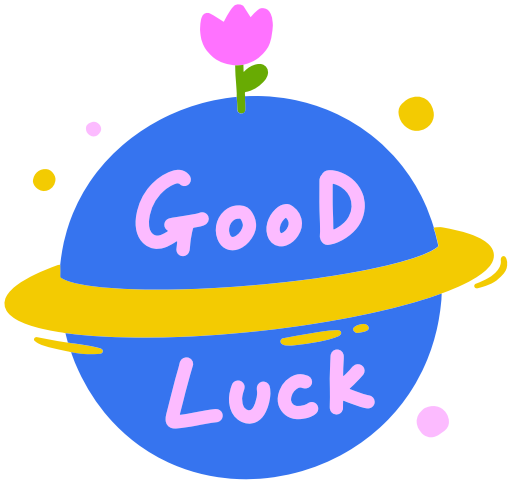

Colour picture:

Colour her **left** hand **red**.

Colour her **right** hand **blue**.

Colour her **left** shoe **green**.

Colour her **right** shoe **yellow**.

Colour the **left** flower **red**.

Colour the **right** flower **yellow**.